EXERCISE 4

1. Write the mass of each of the following.

(a)

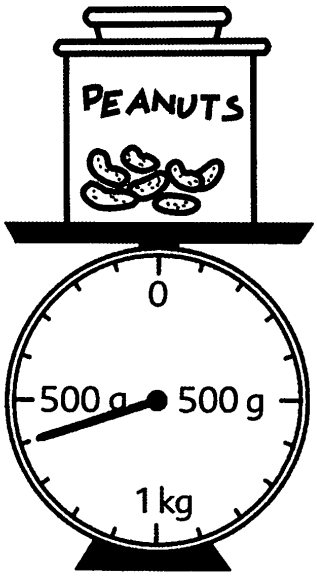

_____ kg _____ g

(b)

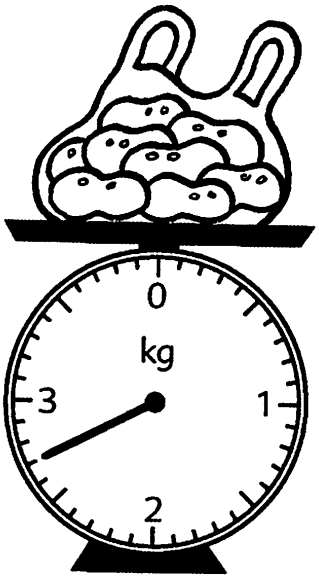

_____ kg _____ g

(c)

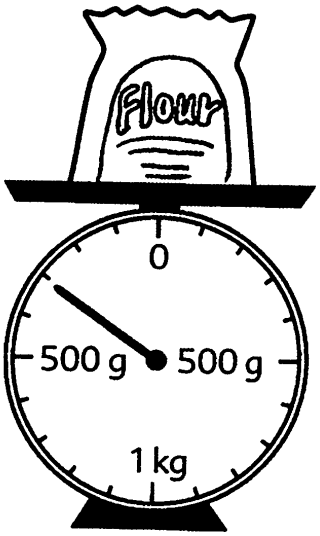

_____ kg _____ g

(d)

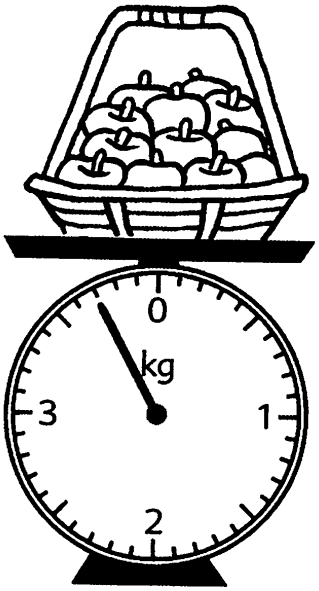

_____ kg _____ g